Date Name

Penny

Front

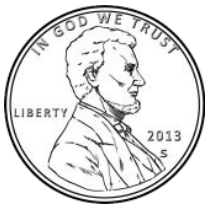

Back

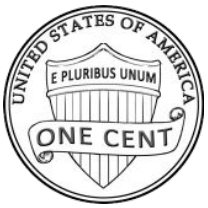

A penny is worth __ cent.

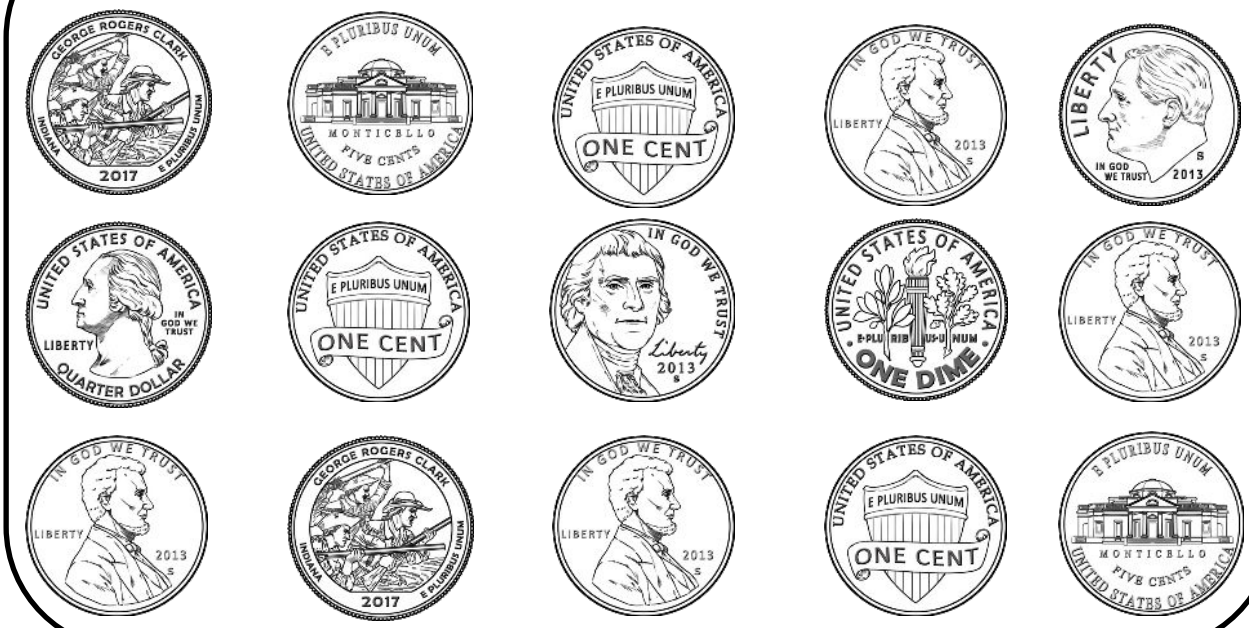

Color in all the pennies

How many pennies did you find?

_____

How much are they worth?

_____

©Supporting Special Learners

Date _____ Name_____

Coin Match

Match the coins with their value

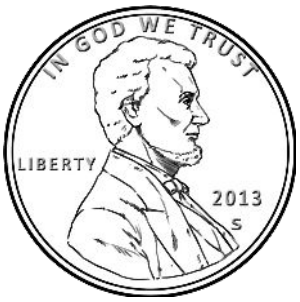

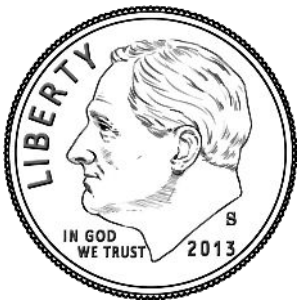

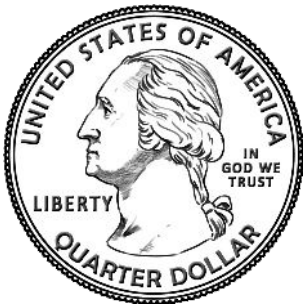

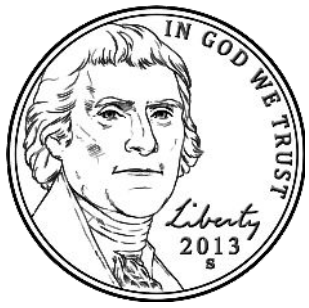

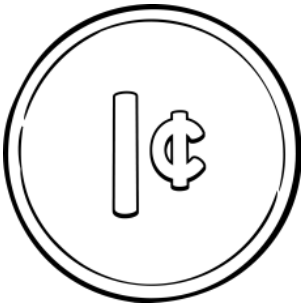

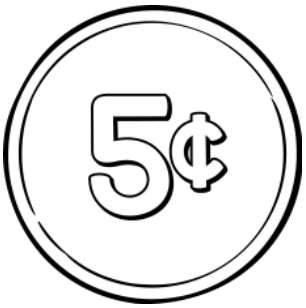

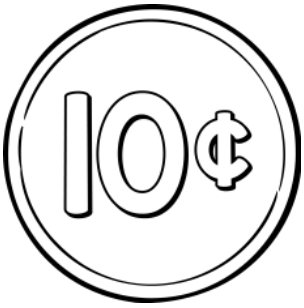

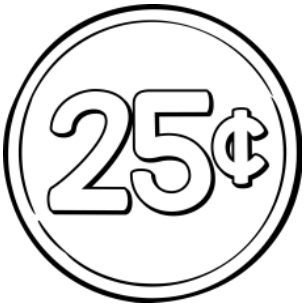

©Supporting Special Learners

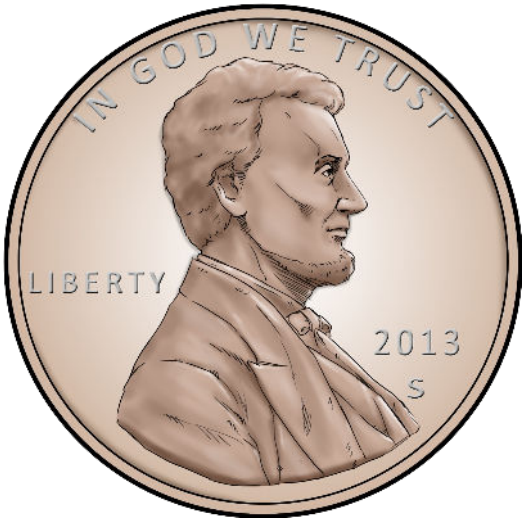

©Supporting Special Learners

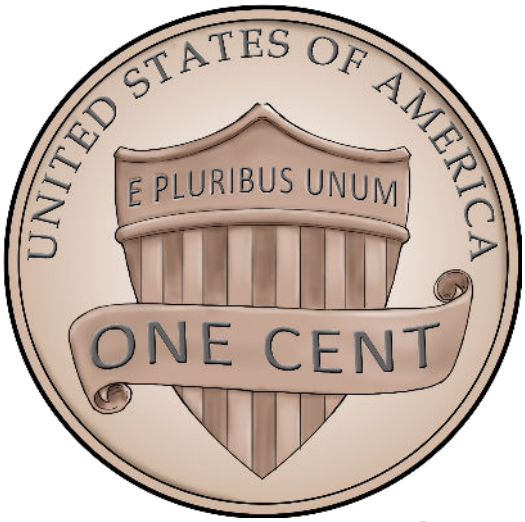

5¢

1¢

10¢

©Supporting Special Learners

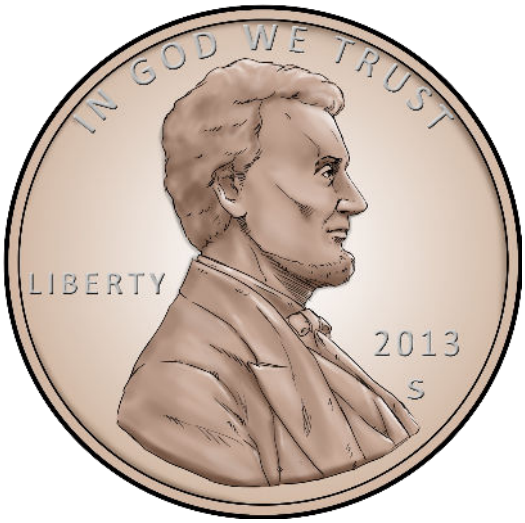

1¢

10¢

5¢

©Supporting Special Learners

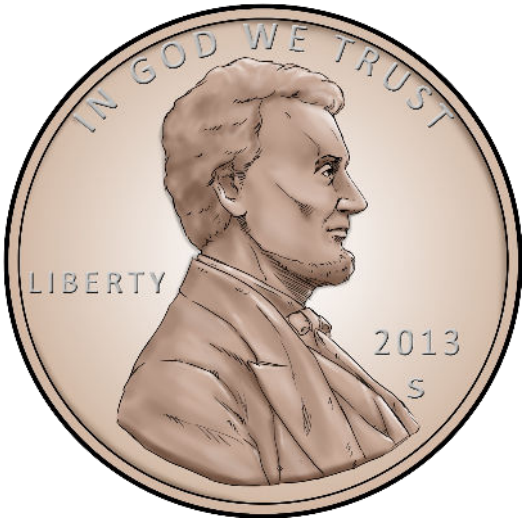

10¢

5¢

1¢

©Supporting Special Learners

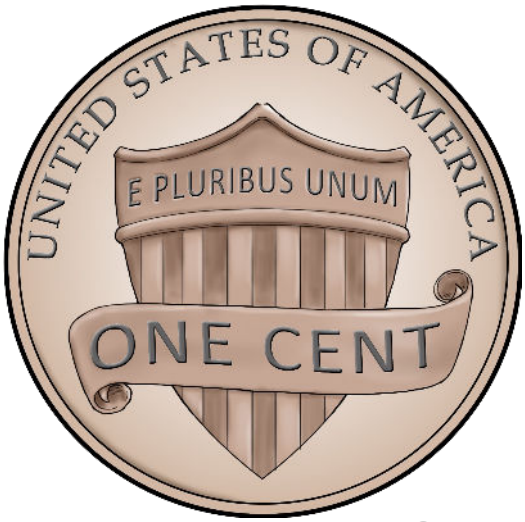

Nickel

Penny

Dime

©Supporting Special Learners

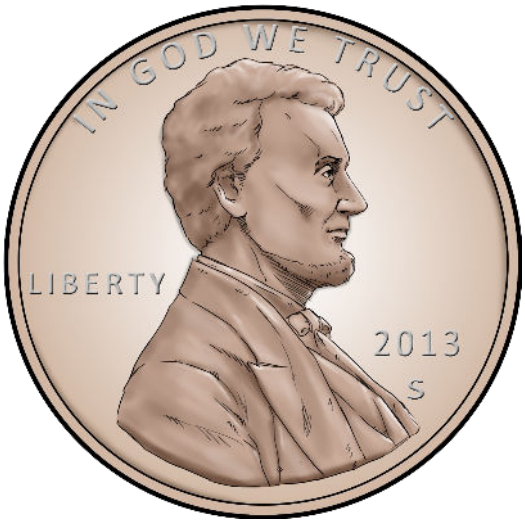

Quarter

Dime

Penny

©Supporting Special Learners

Penny

Nickel

Quarter

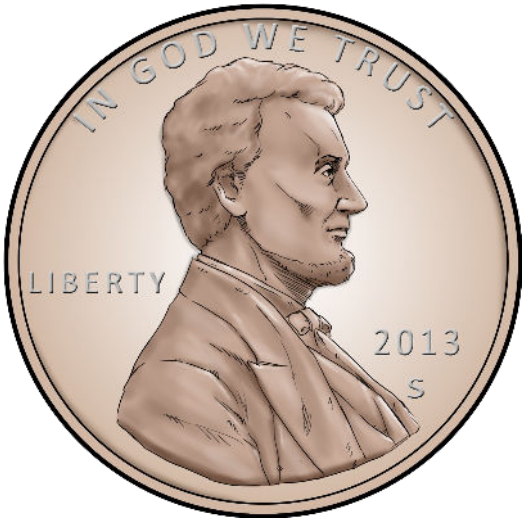

©Supporting Special Learners

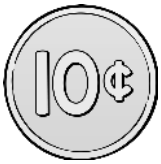

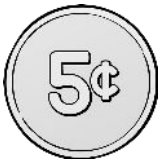

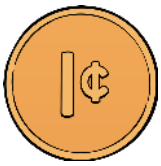

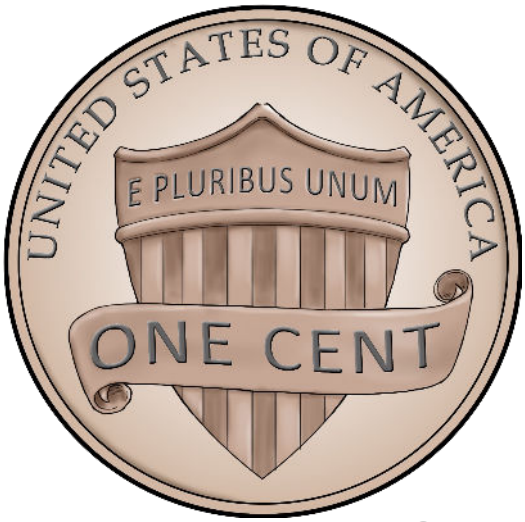

©Supporting Special Learners

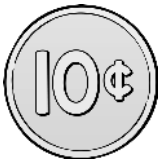

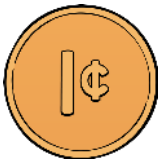

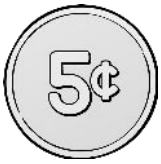

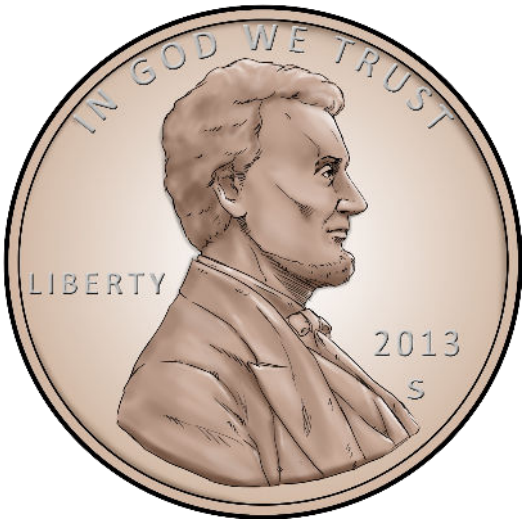

©Supporting Special Learners

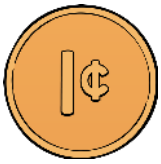

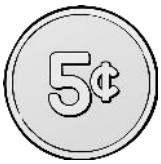

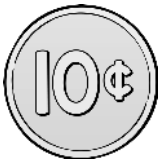

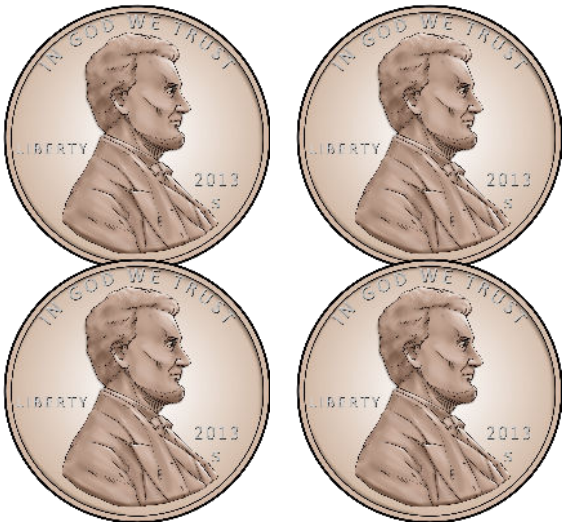

©Supporting Special Learners

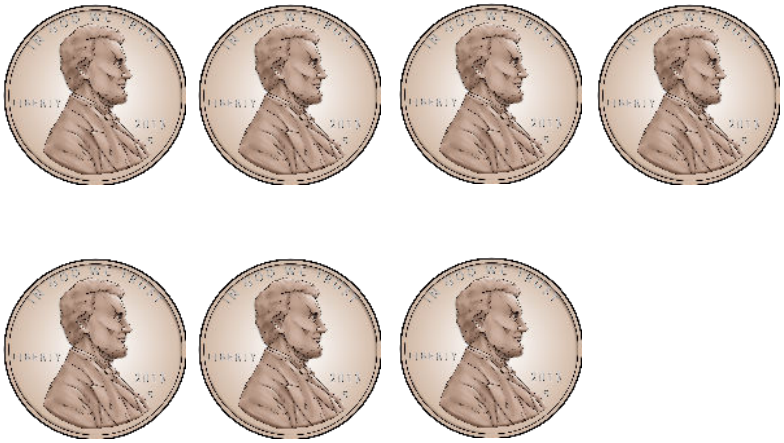

2¢

3¢

4¢

©Supporting Special Learners

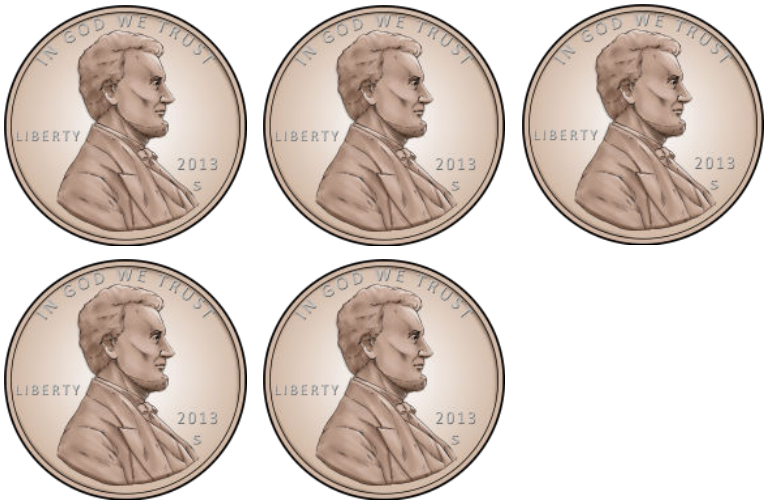

7¢

6¢

8¢

©Supporting Special Learners

4¢

5¢

2¢

print for photo case covers

Adding Coins Up To 25¢

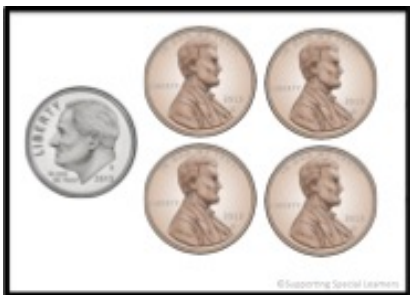

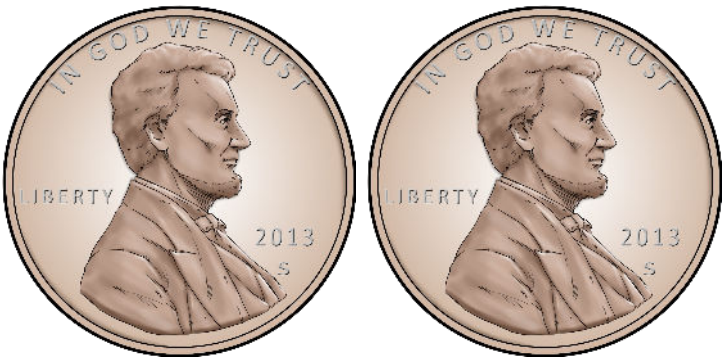

15¢

14¢

9¢

©Supporting Special Learners

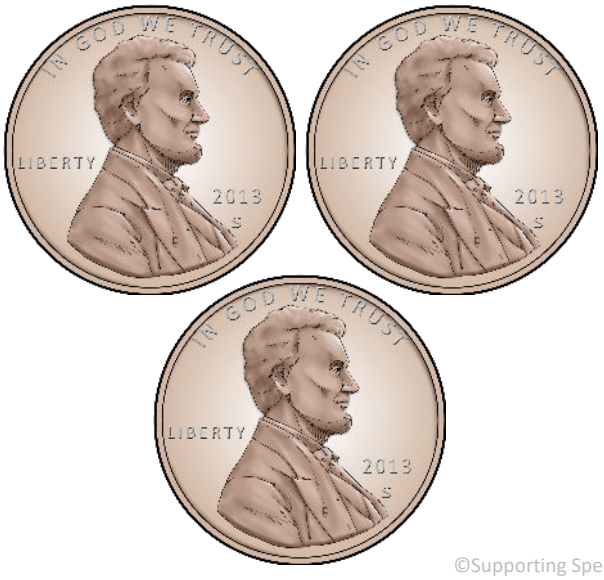

5¢

2¢

10¢

©Supporting Special Learners

3¢

5¢

4¢

©Supporting Special Learners